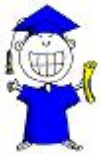

Graad R oefeninge

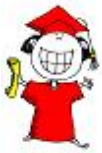

Hoeveel vorms in elke blokkie?

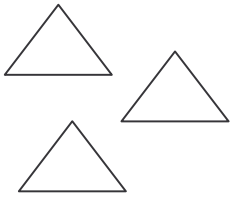	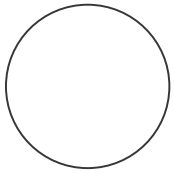	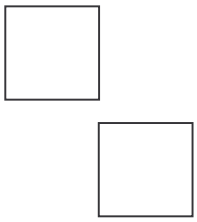	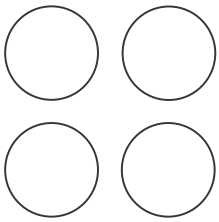	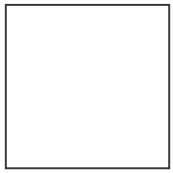
3				

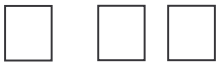		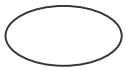	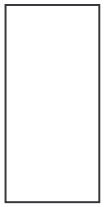	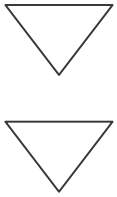

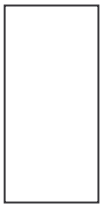	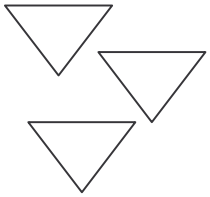	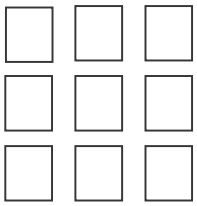	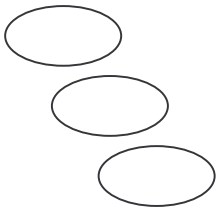	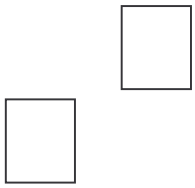